Name: _____ Date: _____

1-9)

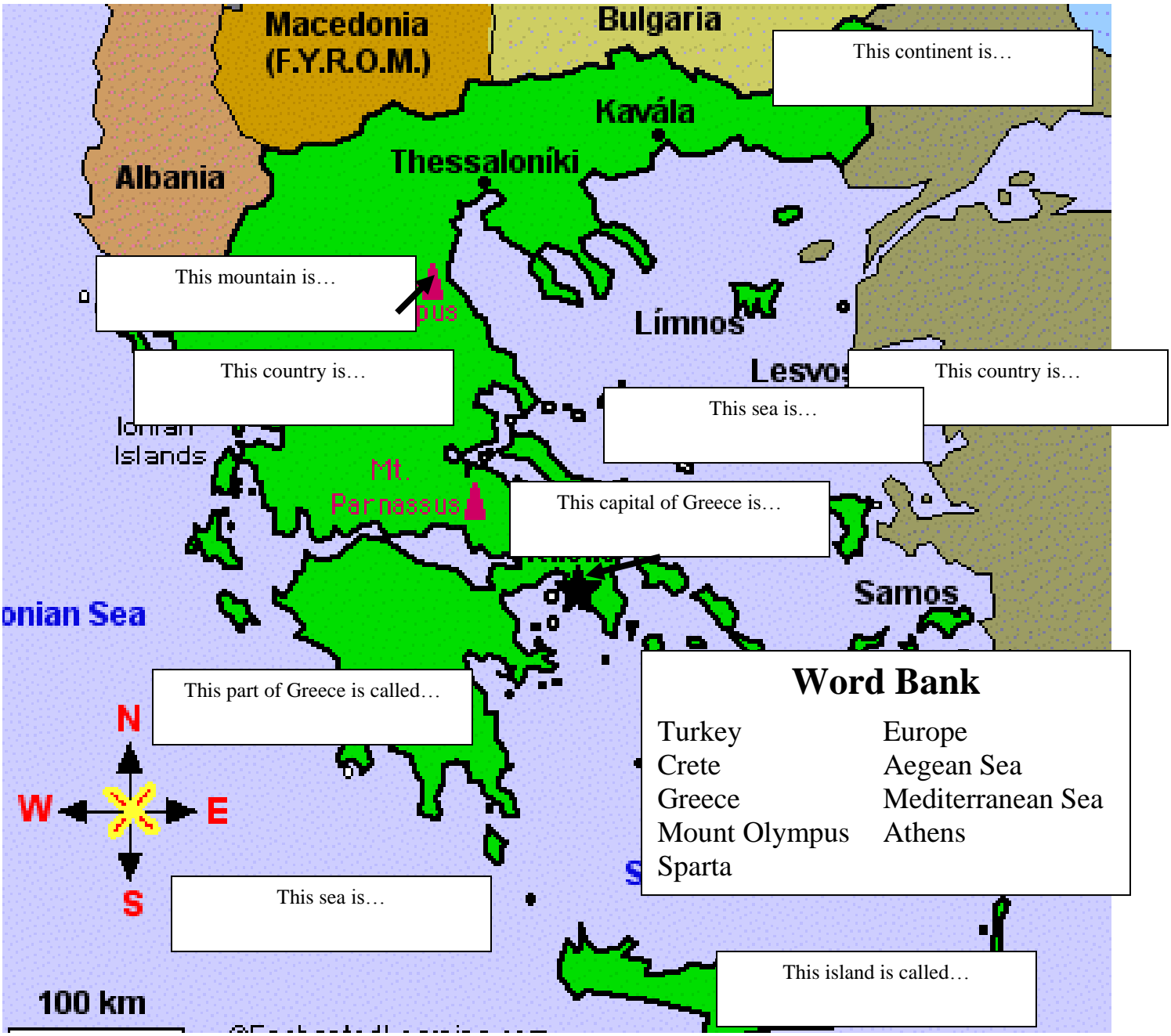

For the following, please place the corresponding letter on the map to label as instructed.

Word Bank

Turkey	Europe
Crete	Aegean Sea
Greece	Mediterranean Sea
Mount Olympus	Athens
Sparta	

Multiple Choice - please write the letter on the line. Use CAPITAL letters only.

10) The mainland body of Greece is a _____.

a) mountain **c) peninsula**

b) subcontinent **d) island**

11) When Greeks farm, they use a method called_____ to make the land easier to work with.

a) terracing **c) multitasking**

b) reshaping **d) Douglas**

Name: _____ Date: _____

12) Greece _____ natural resources such as precious metals.

a) lacked

c) exported

b) had a surplus of

d) ate

13) The three major seasons that played a part in Greek life were the Mediterranean, Aegean, and _____.

a) Red

c) Black

b) Michigan

d) Ionian

14) Which of the following is NOT true? _____

a) The Greeks used seas as transportation routes

b) The Greeks learned to be great shipbuilders and sailors

c) The Greeks were known for their powerful chariots

d) The Navies of the Ancient Greek city-states were extremely important.

15) One of the first Greek civilizations was found on the island of _____.

a) Puerto Rico

c) Crete

b) Limnos

d) Samos

16) The early _____ alphabet resembles our own in some ways.

a) Cretian

c) Athenian

b) Spartan

d) Phoenician

17) The _____ were games held every four years as part of a major festival that honored Zeus.

a) World Cup

c) Greek Games

b) NBA Playoffs

d) Olympics

18) An epic is _____.

a) a long poem telling stories of heroes and gods

c) a short story, using involving animals, that teaches a lesson

b) totally epic bro

d) An event at the Greek Games

Name: _____ Date: _____

<u>Compare and Contrast</u> Athens and Sparta in terms of

19)

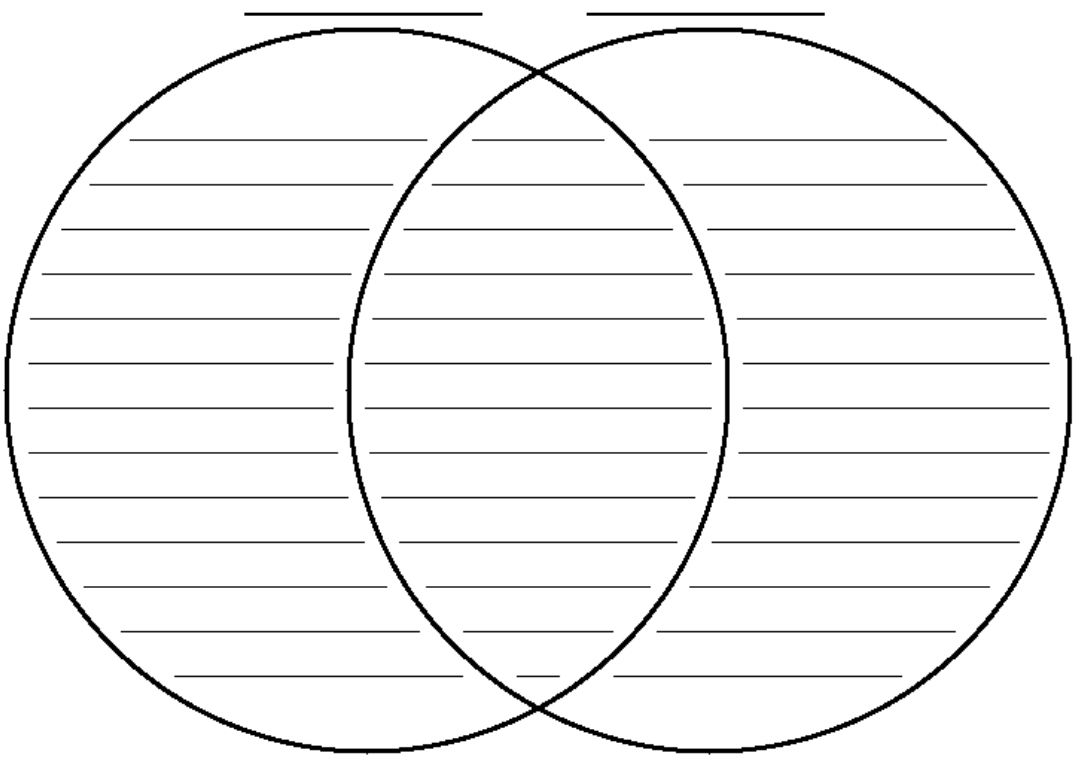

Government

20-22)

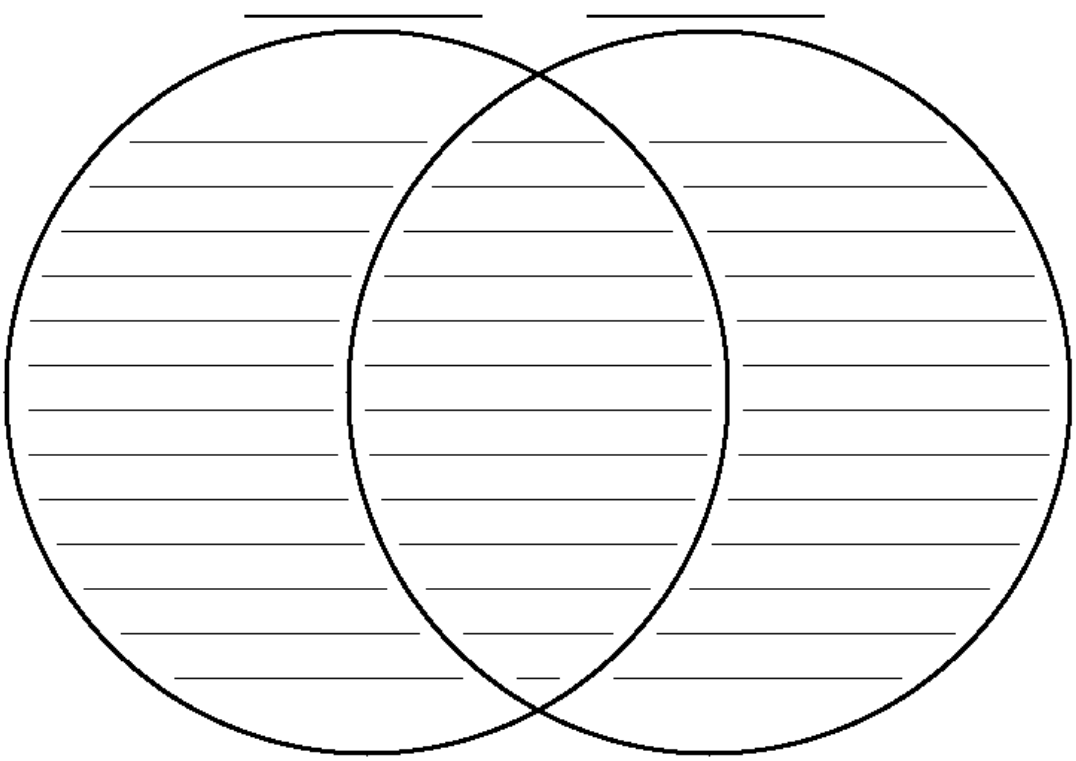

Society, education, and role of women

Name: _____ Date: _____

23) The_____ Wars were fought between Greece and the Persian Empire .

a) Peloponnesian c) Persian

b) Civil d) Greek

24) _____ was the leader during the first part of the (answer to 23).

a) Xerxes c) Hammurabi

b) Darius d) Buddha

25) His son, _____ was the leader during the second part of the Wars.

a) Xerxes c) Hammurabi

b) Darius d) Buddha

26) Greek warriors, known as _____, fought fiercely.

a) Dudes c) Hoplites

b) Army d) Argonauts

27) Greek warriors employed a tactic in which they moved as a unit known as a _____.

a) Army c) Homer

b) Phalanx d) Epic

<u>Match each picture to a type of government</u>

28) 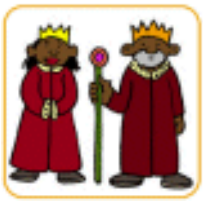

29) 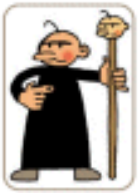

30) 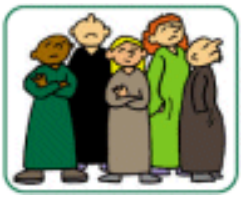

31) 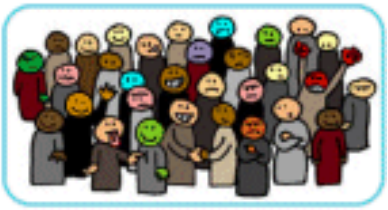

_____ _____ _____ _____

a) Oligarchy c) Democracy

b) Monarchy Tyranny

Name: _____ Date: _____

Fill in the boxes with the correct Gods from the list to the right …

Name of God	God of What

Greek Gods and Goddesses

Zeus	Dionysus
Hera	Aires
Aphrodite	Athena
Hades	Poseidon

<u>Short Answer - Pick 3 questions and answer on a separate sheet of paper.</u>

1) Why would the rugged geography make it difficult to unify Greece? Explain the potential problems and describe the way Greece worked as a result.

2) Considering their cultures, why do you think democracy developed in Athens and not in Sparta?

3) How did Solon's reforms change Athenian society? What about Cleisthenes?

4) What role did myths and gods/goddesses play in the life of an Ancient Greek?

5) What are some of the advantages and disadvantages of Democracy? How did Greek democracy differ from our own?